CAPM1: Qualitative graphs: Given v-t graph: A

Directions: In each problem you are given a velocity-time graph that describes an object's motion. The tick marks on the time axis indicate the different "parts" of the motion.

(a) Sketch a possible position-time and the corresponding acceleration-time graph.
(b) Sketch a motion map that includes one change-in-velocity vector and one acceleration vector for each part of the motion.
(c) For each part of the motion, describe the direction the object is moving and what is happening to its speed

1.

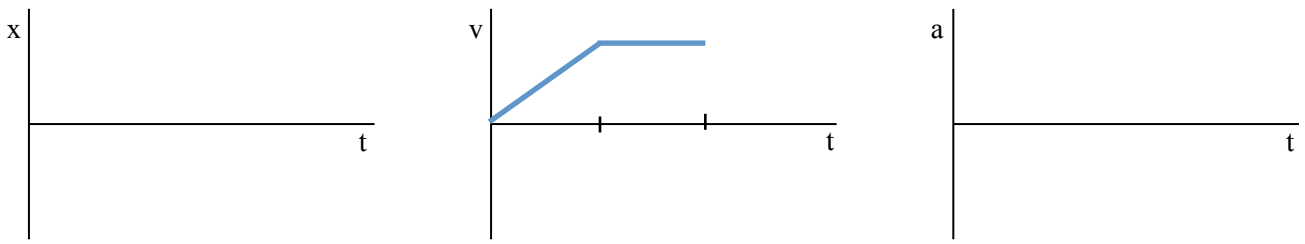

2.

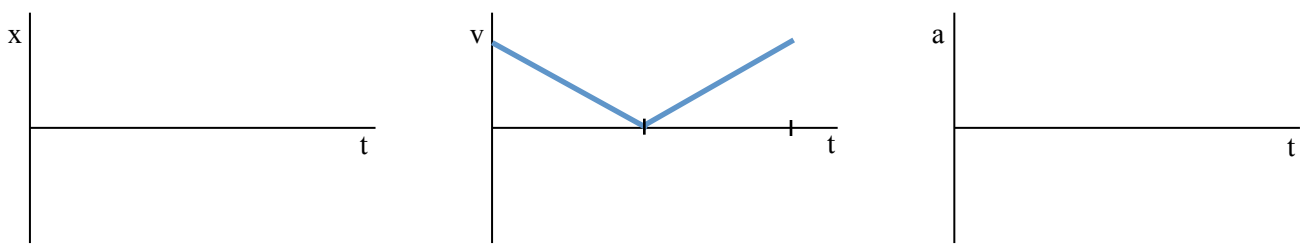

3.

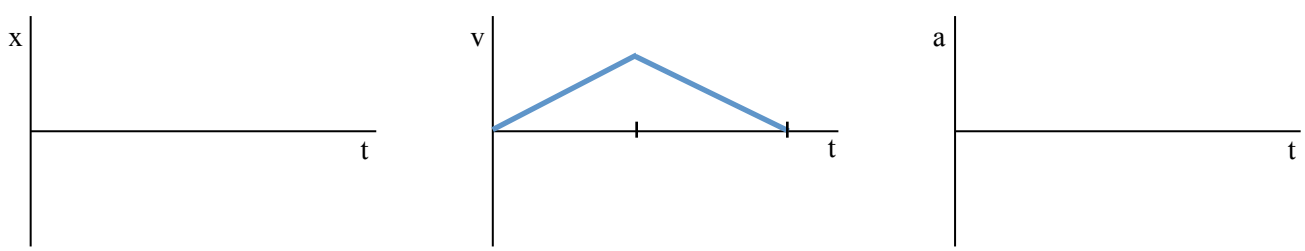